Visualizing halves

In which of the following diagrams is half of the figure shaded?

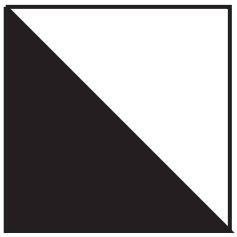

a

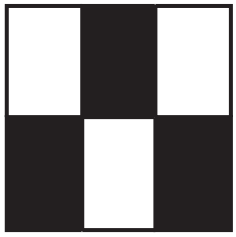

b

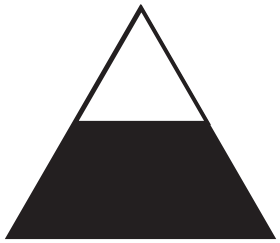

c

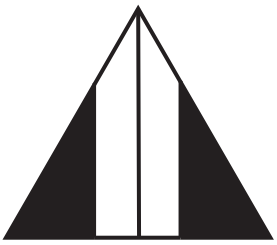

d

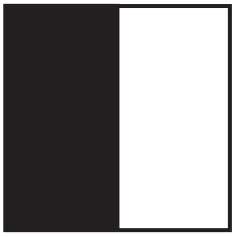

e

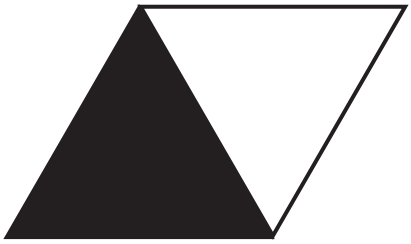

f

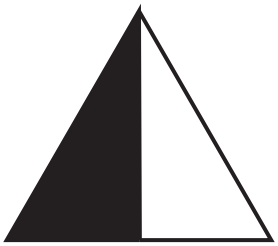

g

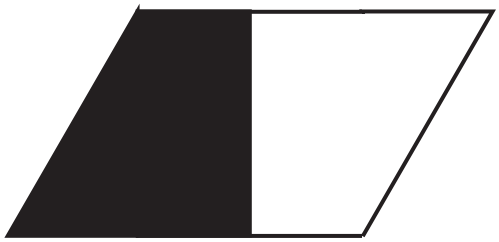

h

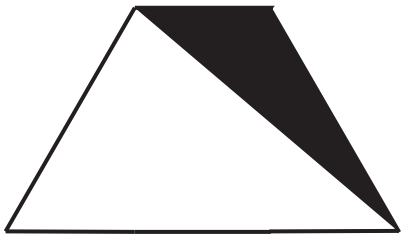

i

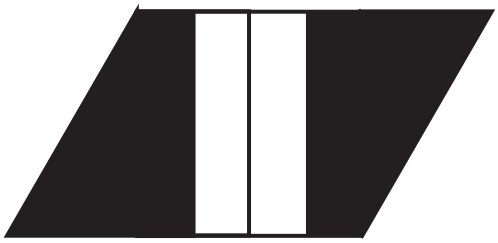

j

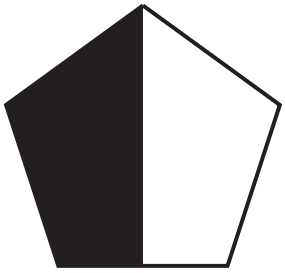

k

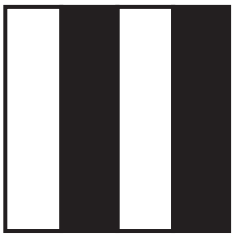

l

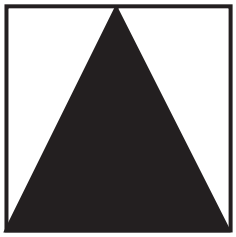

m

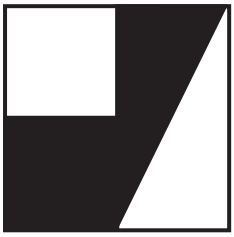

n

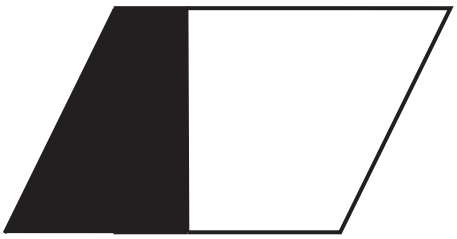

o

Courtesy Grayson Wheatley, Florida State University